Name _____ Spring 2009

CHEM 0203 Quiz 4 (4/29)

(Quiz 3 canceled by popular request)

1. a. Circle the aromatic molecules in the list below.
   b. For molecules that are not aromatic, explain why the molecule isn't aromatic, based on the rules we use for determining aromaticity.

i. 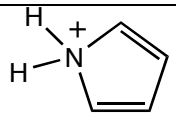	ii. 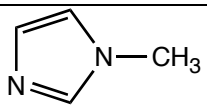	iii. 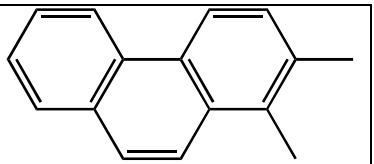
iv. 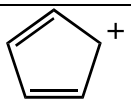	v. 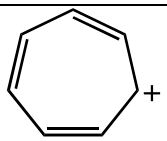	vi. 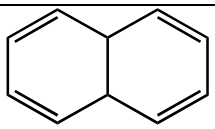

2.

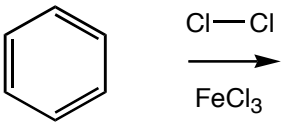

Predict the product and draw the mechanism for the reaction of Cl_2 and $FeCl_3$ with benzene.